Counting Shapes

Name:

Count the number of shapes shown.

1) 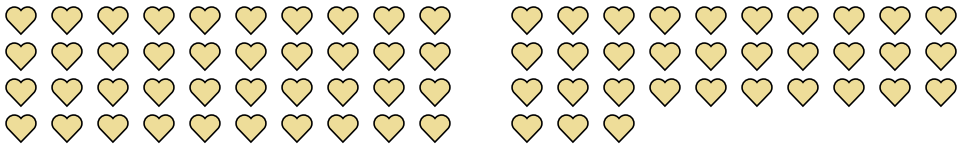

2) 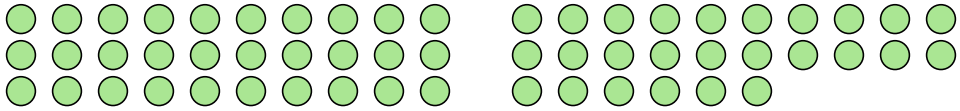

3) 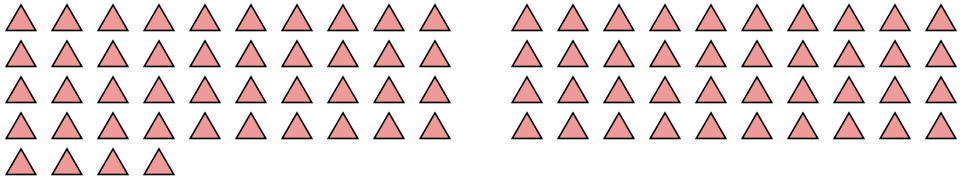

4) 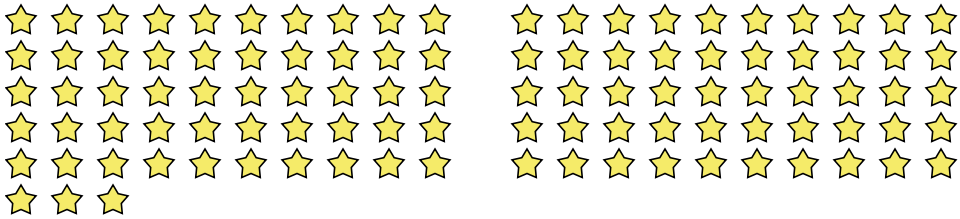

5) 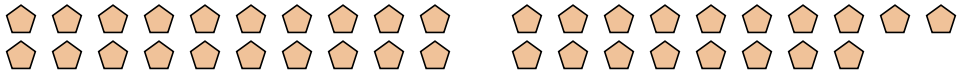

Answers

1. _____
2. _____
3. _____
4. _____
5. _____

1-5	80	60	40	20	0

Counting Shapes

Name: **Answer Key**

Count the number of shapes shown.

1) 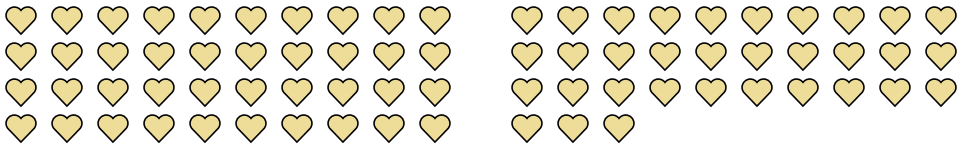

2) 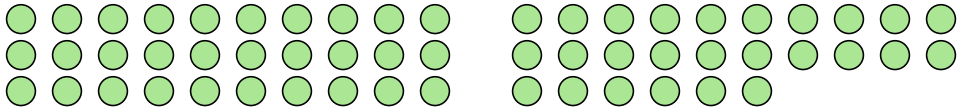

3) 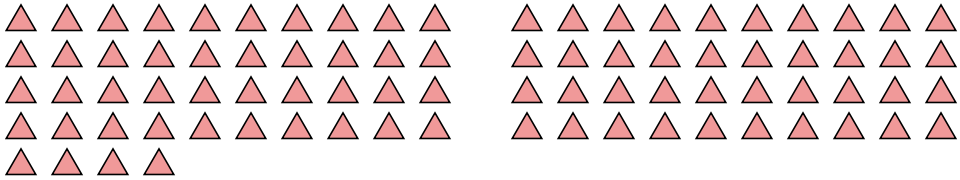

4) 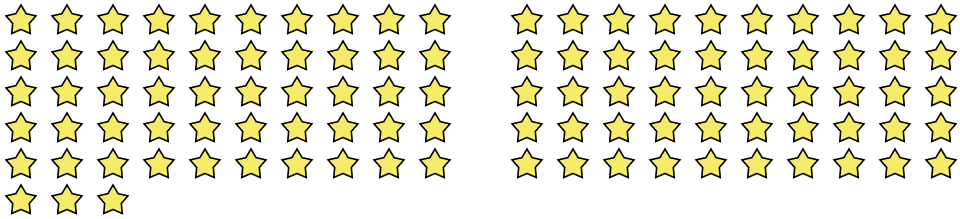

5) 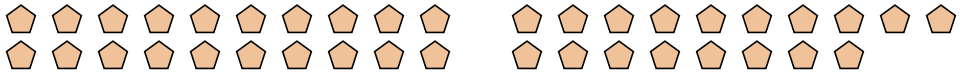

Answers

1. 73
2. 56
3. 84
4. 103
5. 38

1-5	80	60	40	20	0